Algebra 1 **Name _____**
Section 10.4 #1 p572

1.	**4.**
6.	**8.**

	Find the inverse of the function.	Graph the function and its inverse.
17.		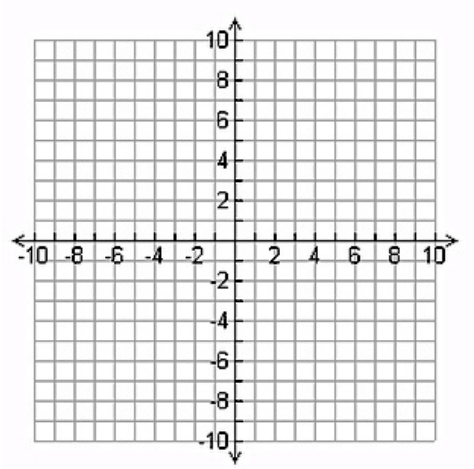
18.		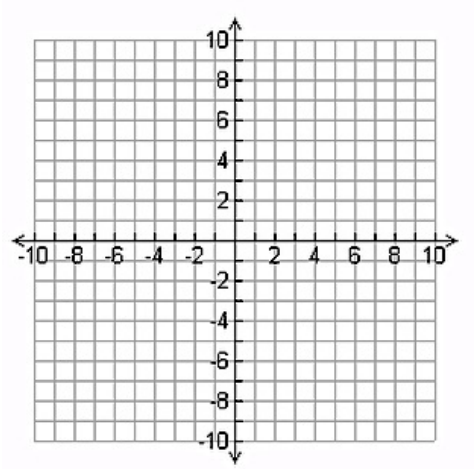

	Find the inverse of the function.	Graph the function and its inverse.
19.		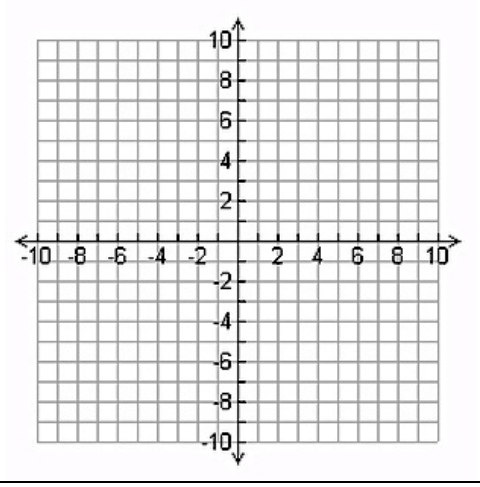
20.		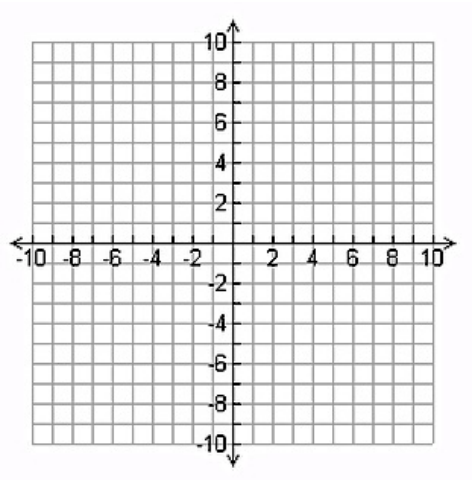

56. _____ & _____ _____ & _____ _____ & _____

64.	**65.**
66.	**67.**